Worksheet 6

Name_____

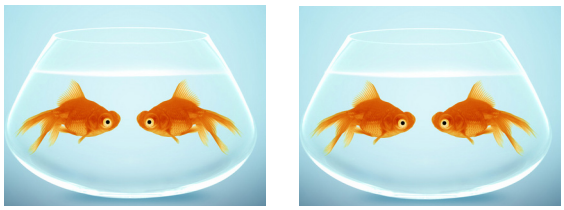

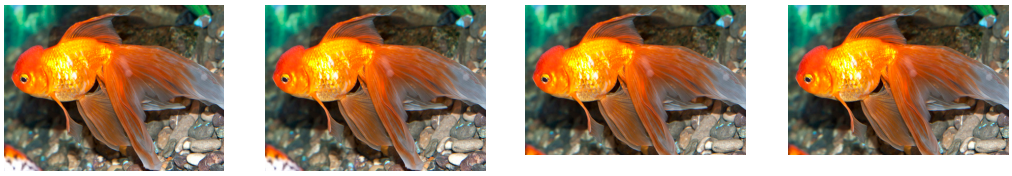

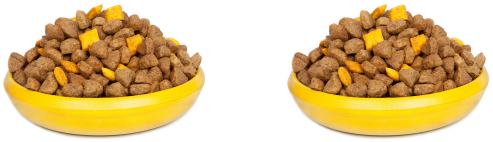

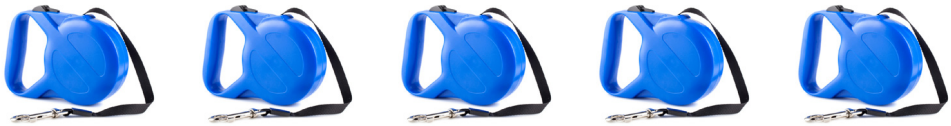

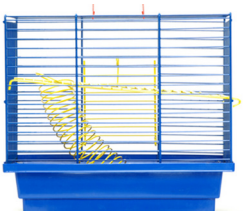

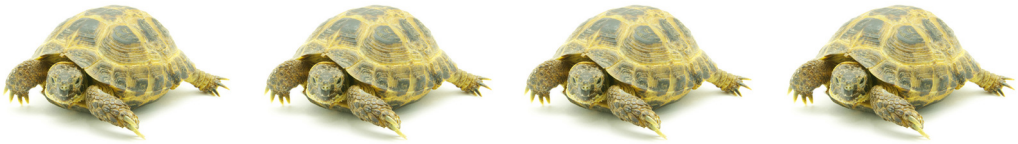

Directions: Count the items and write the correct number.

Worksheet 18

NAME: _____

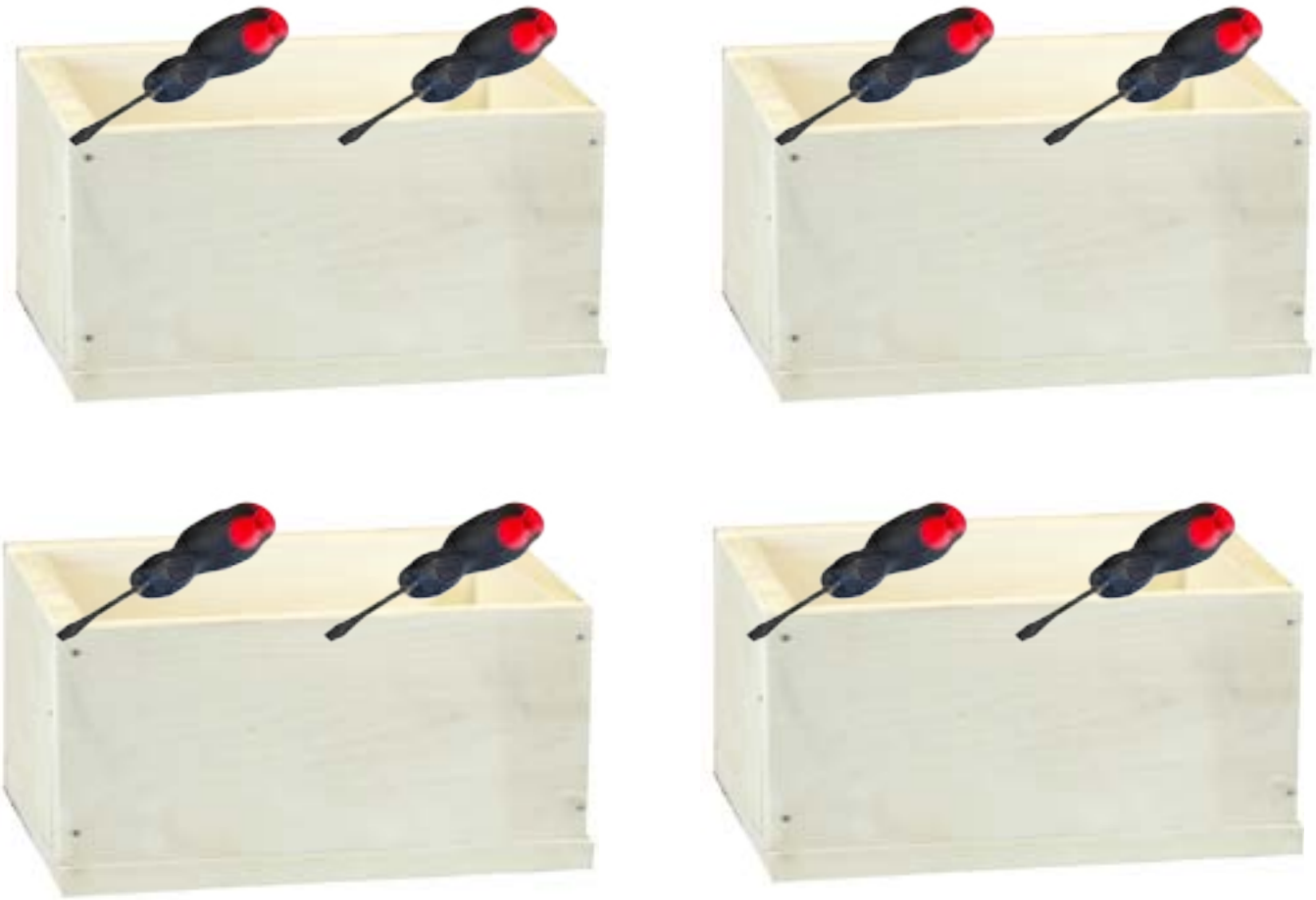

Directions: Each toolbox has ☐ screwdrivers.

There are ◯ toolboxes.

How many screwdrivers are there in all? _____

☐ **X** ◯ **=** _____